$$\frac{2}{3}=\frac{6}{9}$$

$$\frac{4}{8}=\frac{1}{2}$$

擴分和約分

$$\frac{5}{15}=\frac{1}{3}$$

教育出版社有限公司

着色部分佔全圖的幾分之幾？

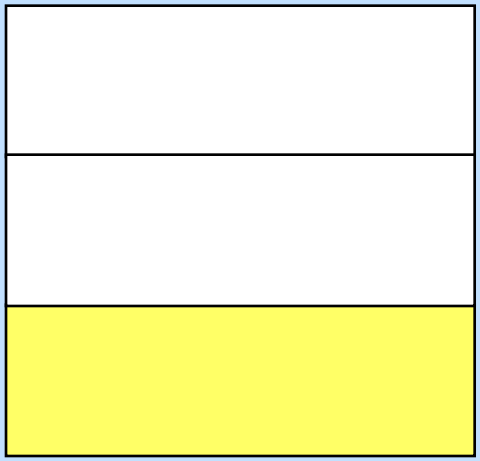

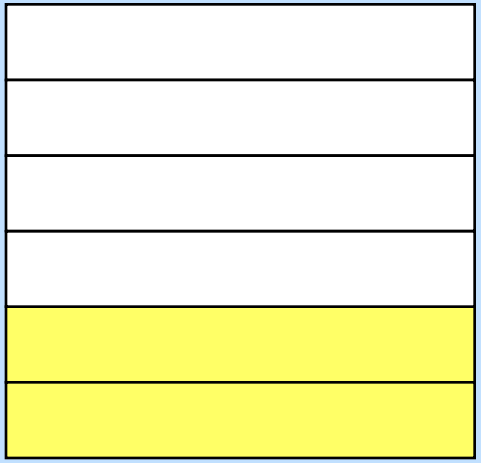

$$\frac{1}{3} = \frac{2}{6}$$

教育出版社有限公司

着色部分佔全圖的幾分之幾？

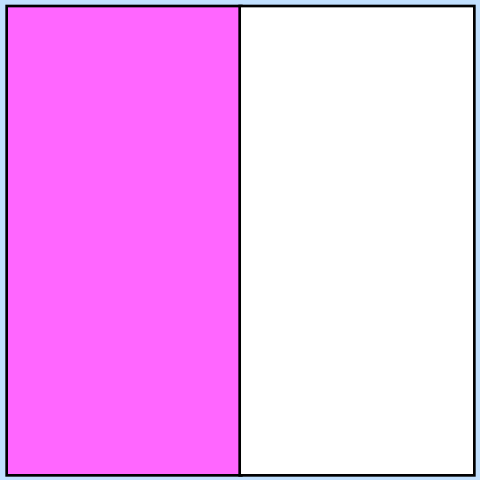

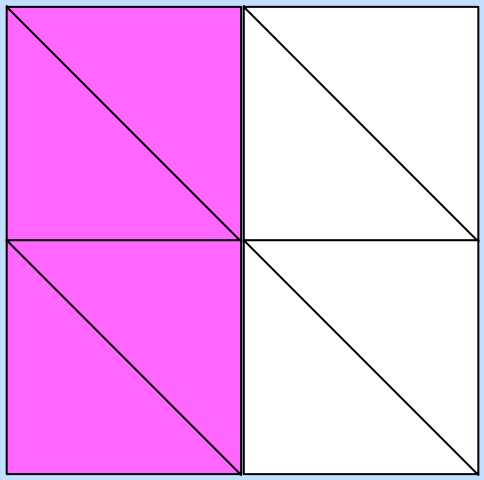

$$\frac{1}{2} = \frac{4}{8}$$

教育出版社有限公司

擴分

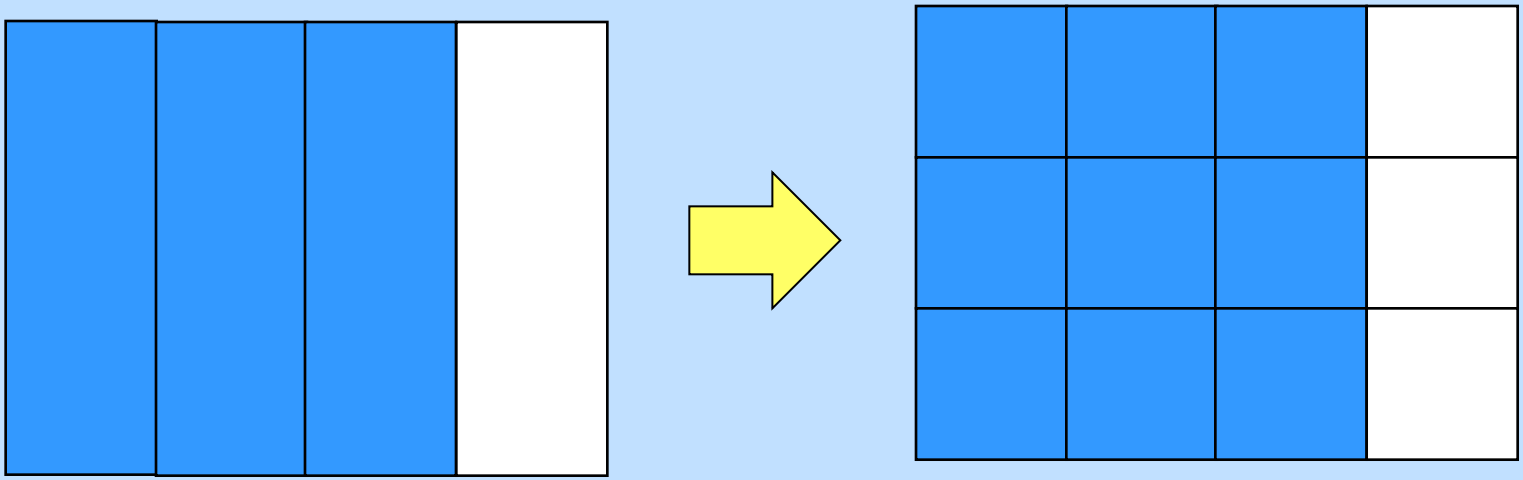

$$\frac{3}{4} = \frac{3 \times 3}{4 \times 3} = \frac{9}{12}$$

教育出版社有限公司

約分

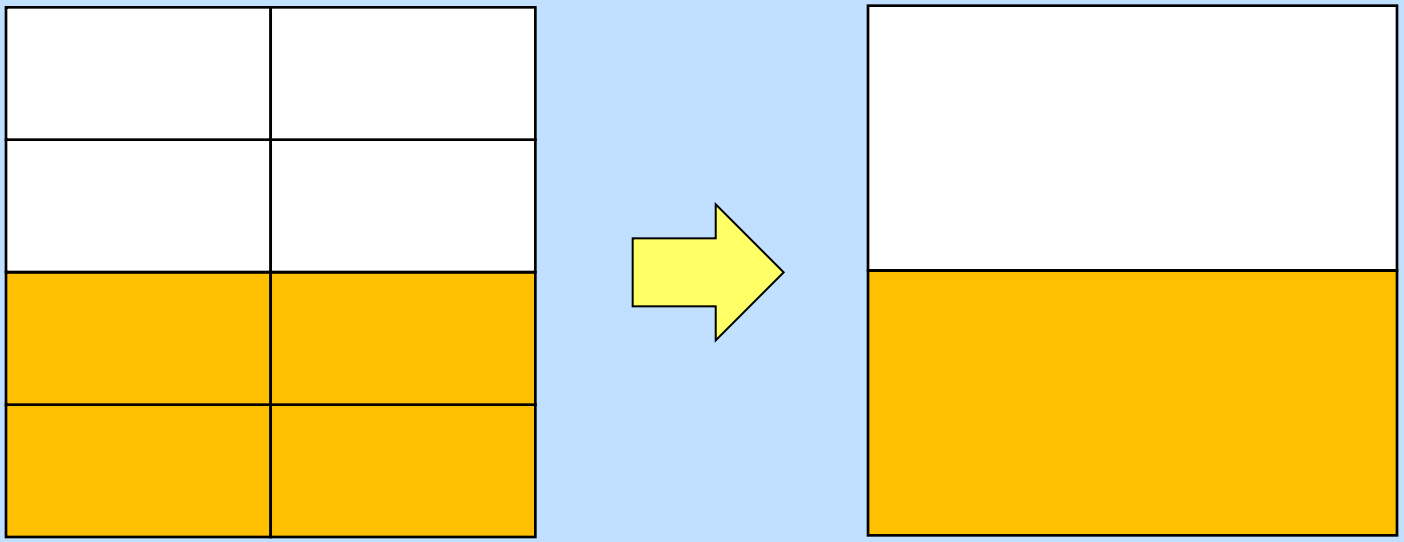

$$\frac{4}{8} = \frac{4 \div 4}{8 \div 4} = \frac{1}{2}$$

教育出版社有限公司

完